Miss I's Around the World Quiz

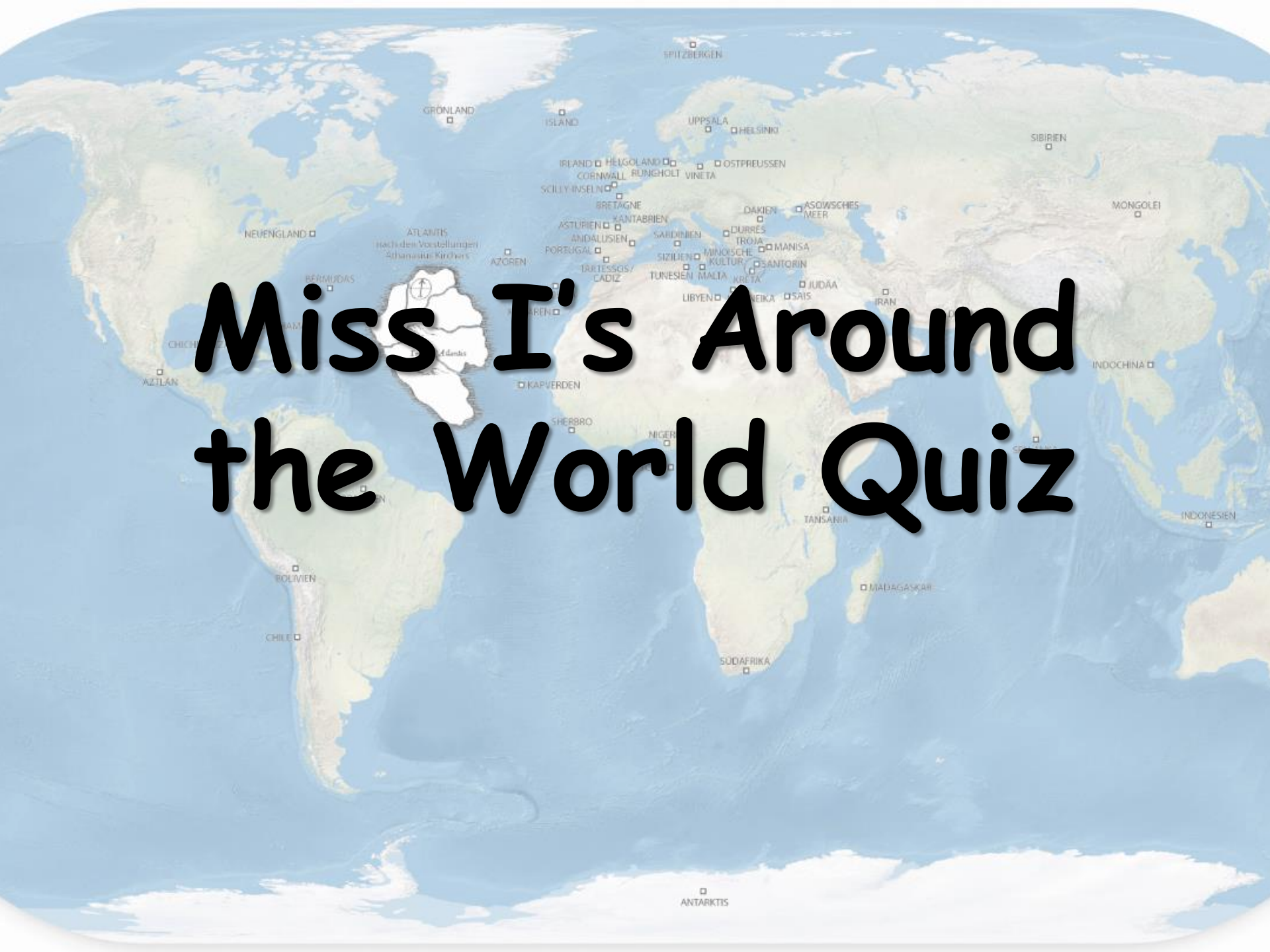

Question 1

Which of the following countries is in North America?

A) Japan

B) Germany

C) Canada

D) Saudi Arabia

Question 2

Which of the following countries is in Europe?

A) Finland

B) Morocco

C) India

D) Sweden

Question 3

Which of the following countries is in Asia?

A) Thailand

B) Spain

C) Brazil

D) Algeria

Question 4

Which of the following countries is in Africa?

A) Papua New Guinea

B) Sweden

C) China

D) Zimbabwe

Question 5

Which of the following countries is in Australasia?

A) Argentina

B) Fiji

C) USA

D) Spain

Question 6

How many continents are there in the world?

A) 3

B) 7

C) 12

D) 9

Question 7

How many countries are there in the world?

A) 1000

B) 197

C) 521

D) 55

Question 8

Which country has the largest population in the world?

A) China

B) Brazil

C) Japan

D) India

Question 9

Which country is the world's largest by land mass?

A) England

B) USA

C) India

D) Russia

Question 10

How many countries make up the United Kingdom?

A) 5

B) 2

C) 3

D) 4

Question 11

Washington DC is the capital city of which country?

A) France

B) Canada

C) USA

D) South Africa

Question 12

Wellington is the capital city of which country?

A) Japan

B) Italy

C) Pakistan

D) New Zealand

Question 13

Berlin is the capital city of which country?

A) China

B) Germany

C) Austria

D) Ghana

Question 14

Athens is the capital city of which country?

A)Greece

B) Belgium

C) Turkey

D) Switzerland

Question 15

Tokyo is the capital city of which country?

A) India

B) South Korea

C) Mexico

D) Japan

In the next 5 questions you will see an image of a famous place or landmark. You simply need to recognise the photo and then work out which country it is situated in

Question 16

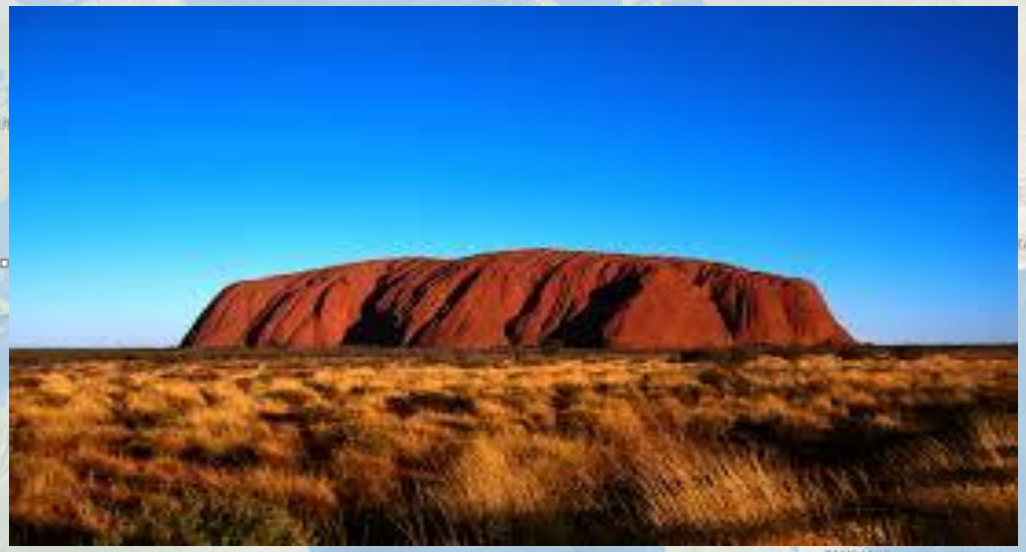

A) Australia

B) Pakistan

C) USA

D) Iraq

Question 17

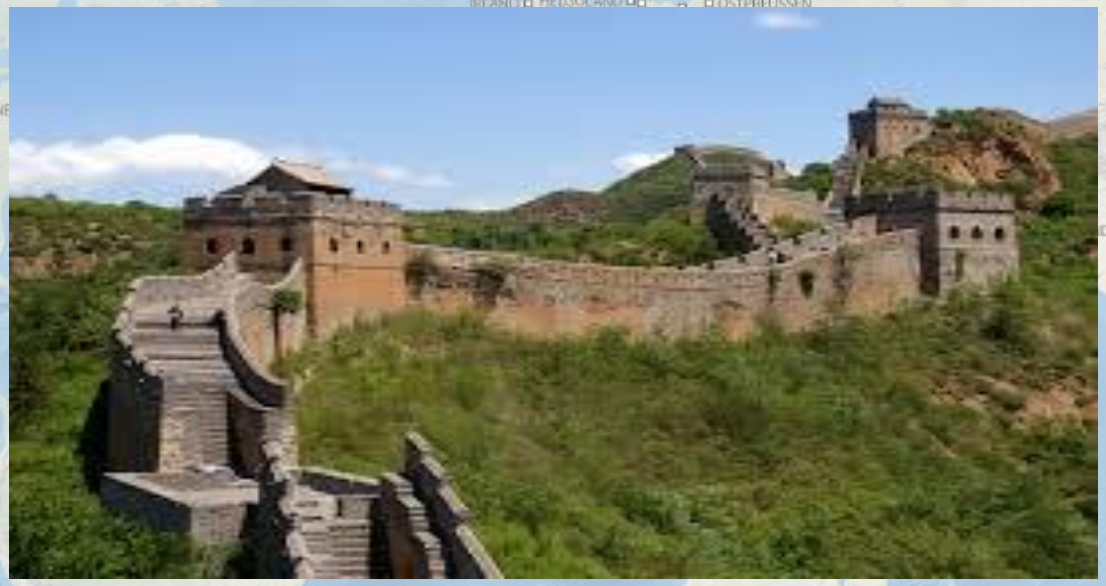

A) Canada

B) Slovakia

C) Paraguay

D) China

Question 18

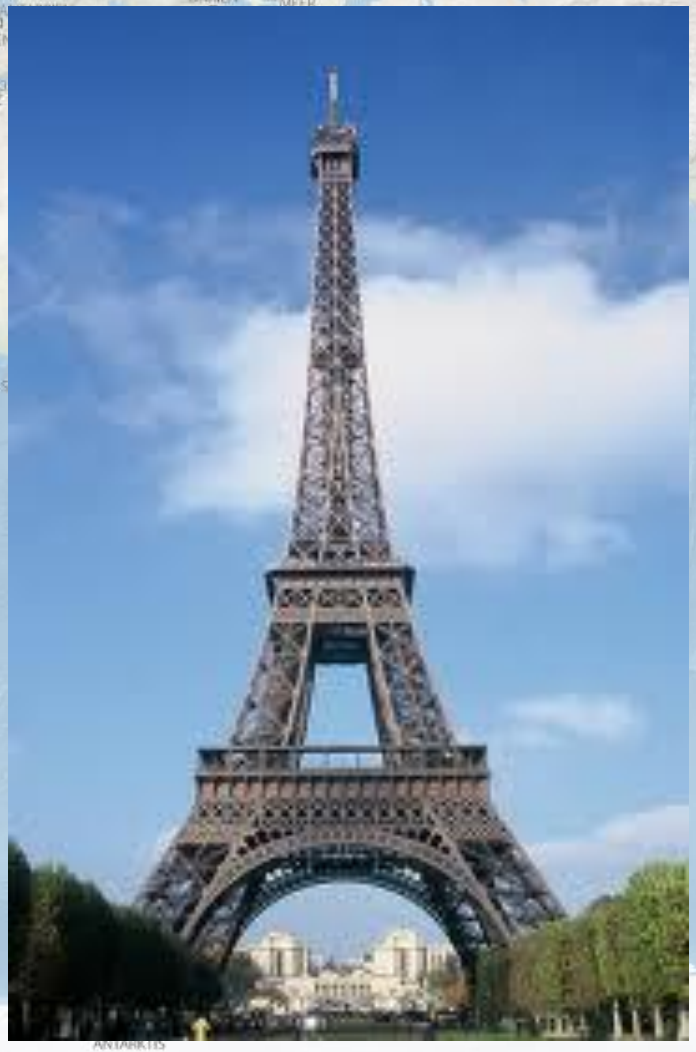

A) France

B) Belgium

C) Holland

D) Portugal

Question 19

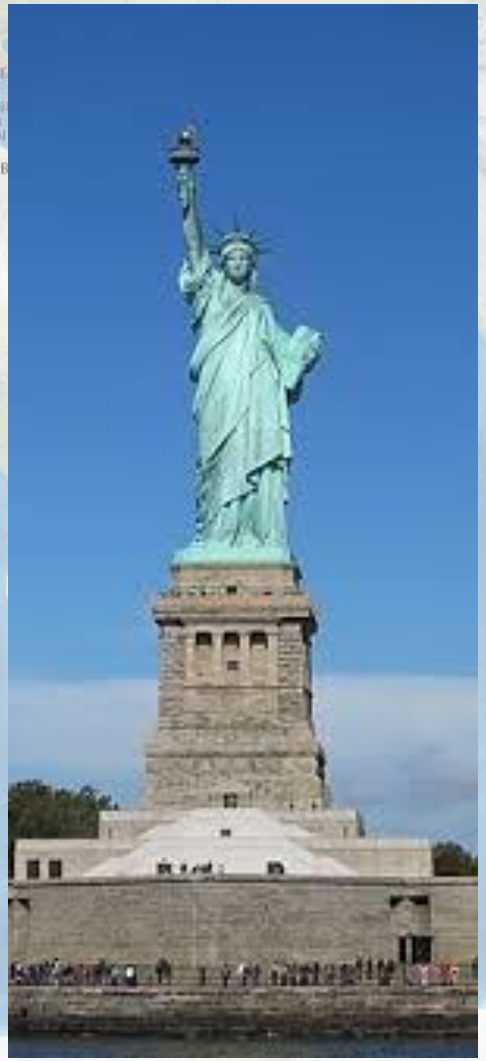

A) Japan

B) USA

C) UK

D)Australia

Question 20

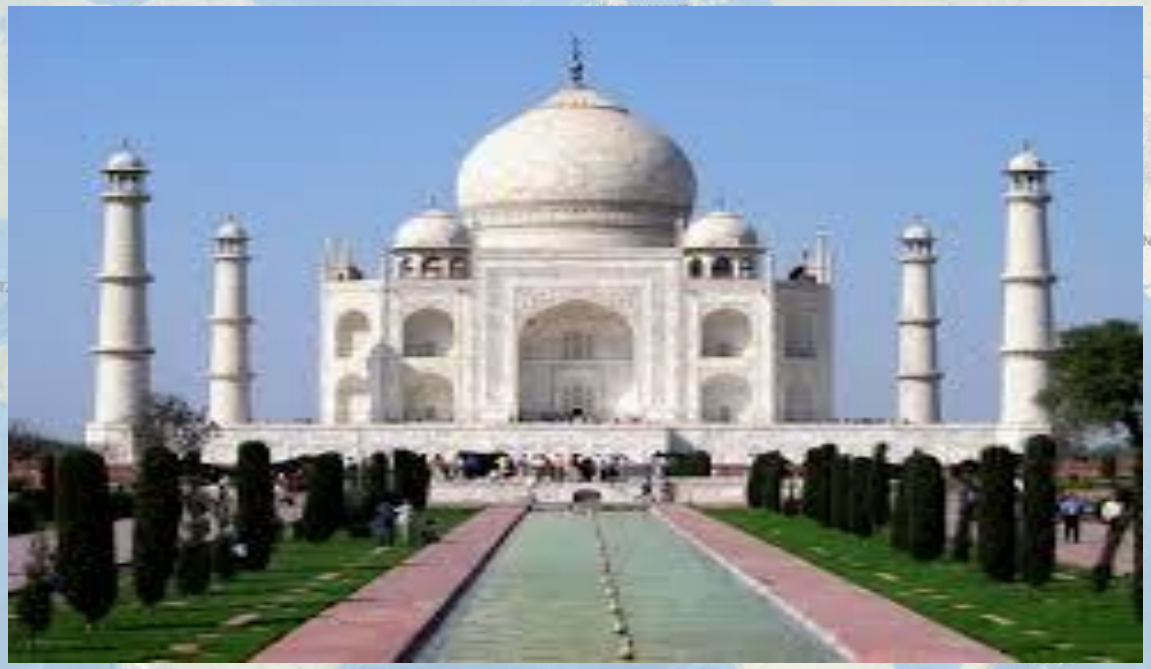

A) China

B) India

C) Mexico

D) Chile

In the next 5 questions you will see an image of a countries flag. You simply need to identify which country the flag represents.

Question 21

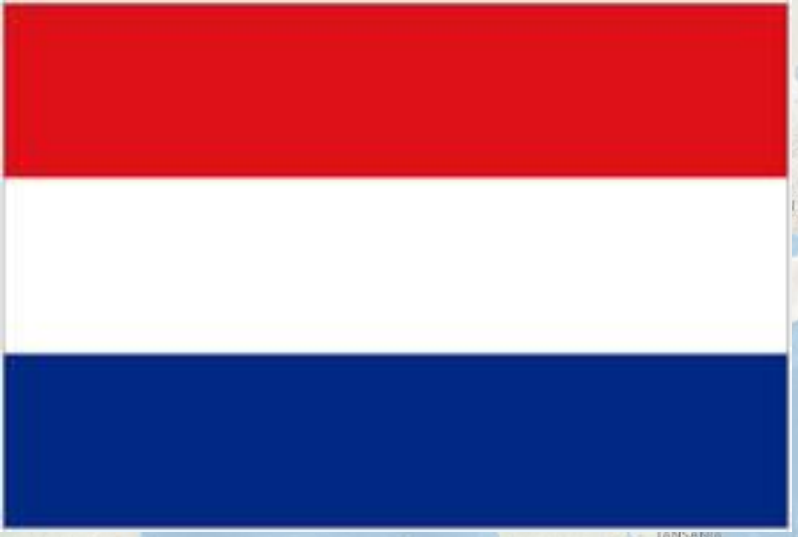

A) Holland

B) France

C) Spain

D) Germany

Question 22

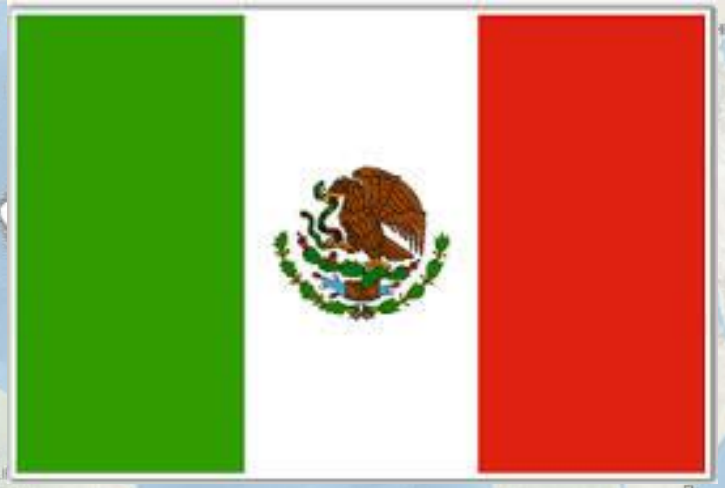

A) China

B) Belgium

C) Mexico

D) Egypt

Question 23

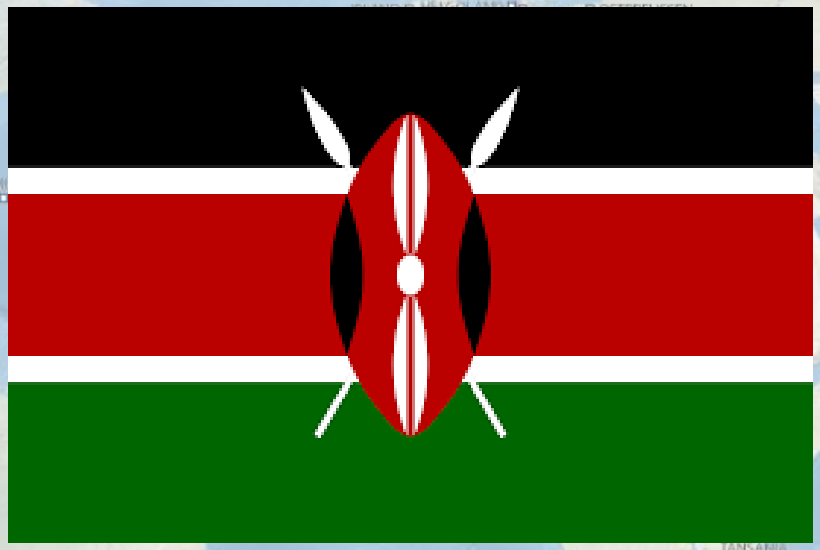

A) Zimbabwe

B) Egypt

C) Nigeria

D) Kenya

Question 24

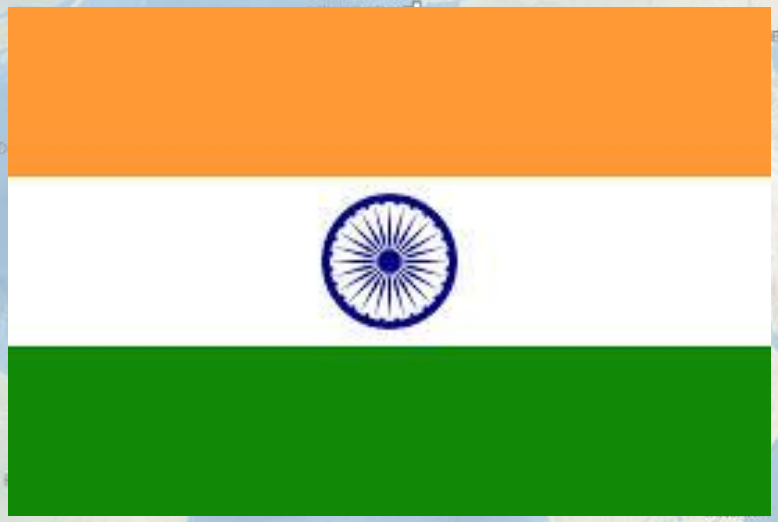

A) India

B) Japan

C) Thailand

D) Algeria

Question 25

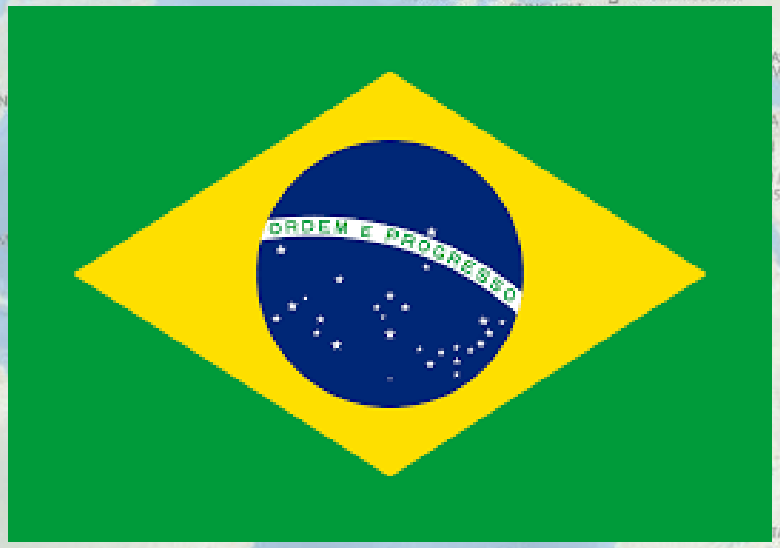

A) Uruguay

B) Venezuela

C) Colombia

D) Brazil

In the final 5 questions you will see a picture of a countries outline (border). You need to identify which country is shown in the image.

Question 26

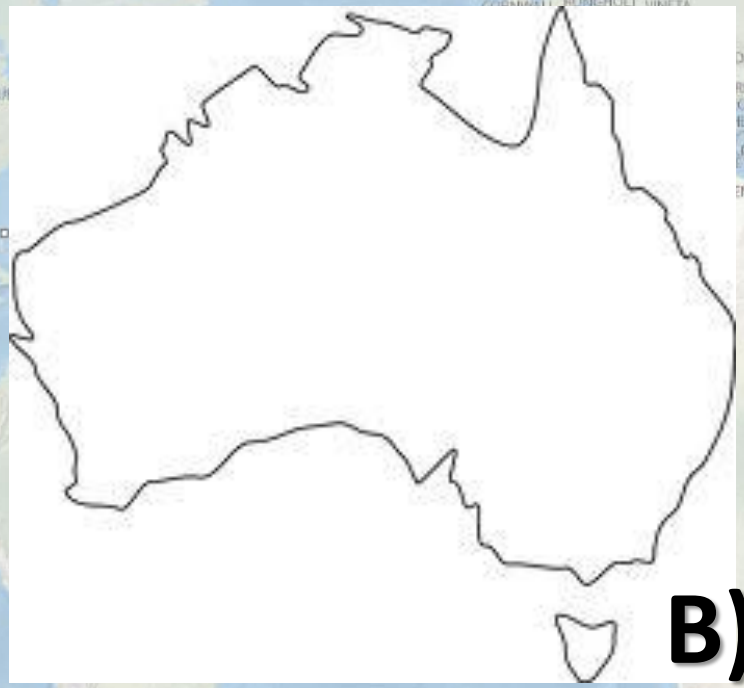

A) UK

B) Australia

C) Brazil

D) Malaysia

Question 27

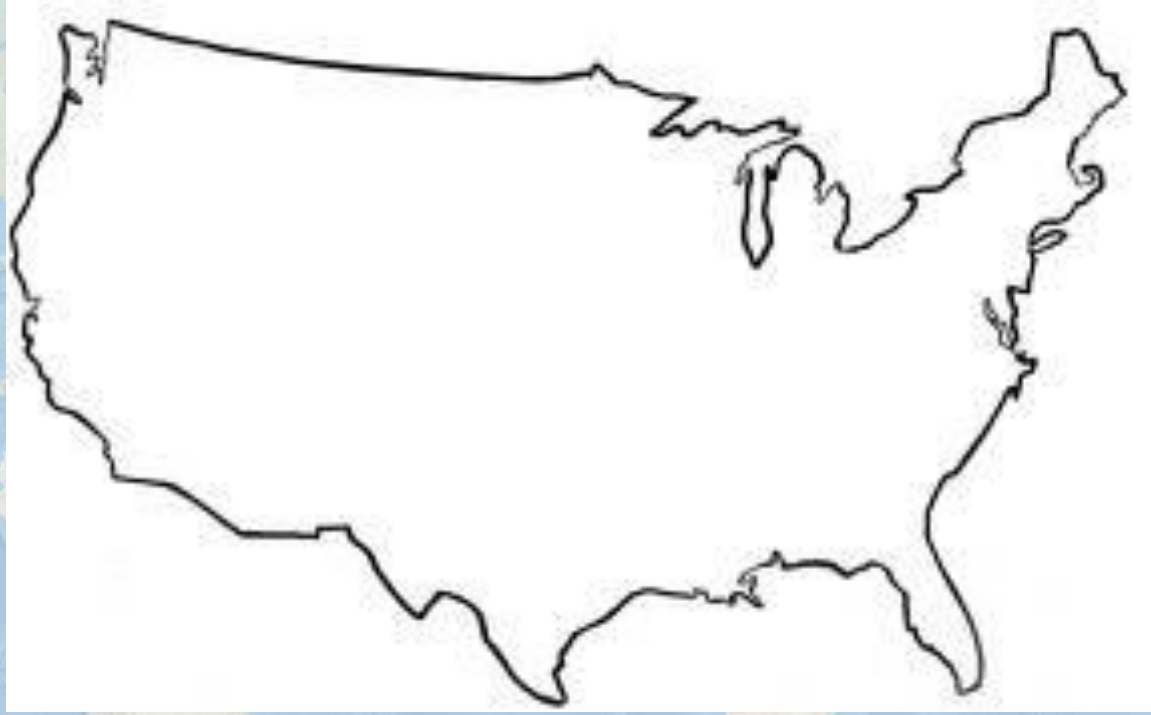

A) China

B) USA

C) Canada

D) South Africa

Question 28

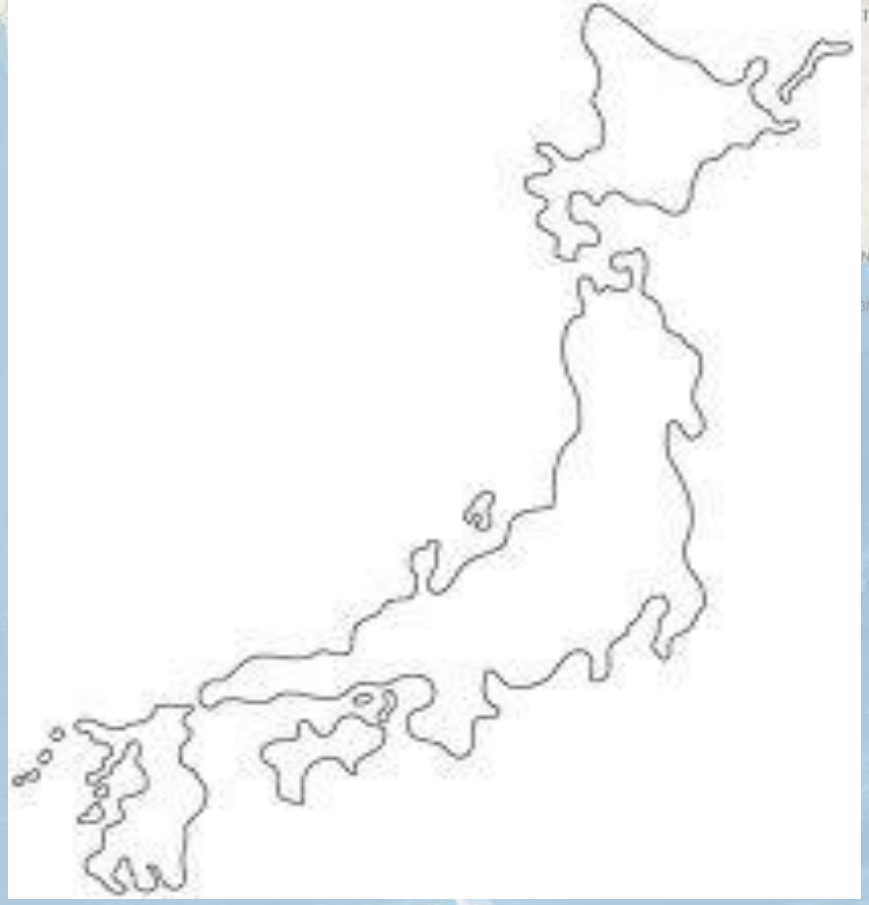

A) Chile

B) Peru

C) Japan

D) New Zealand

Question 29

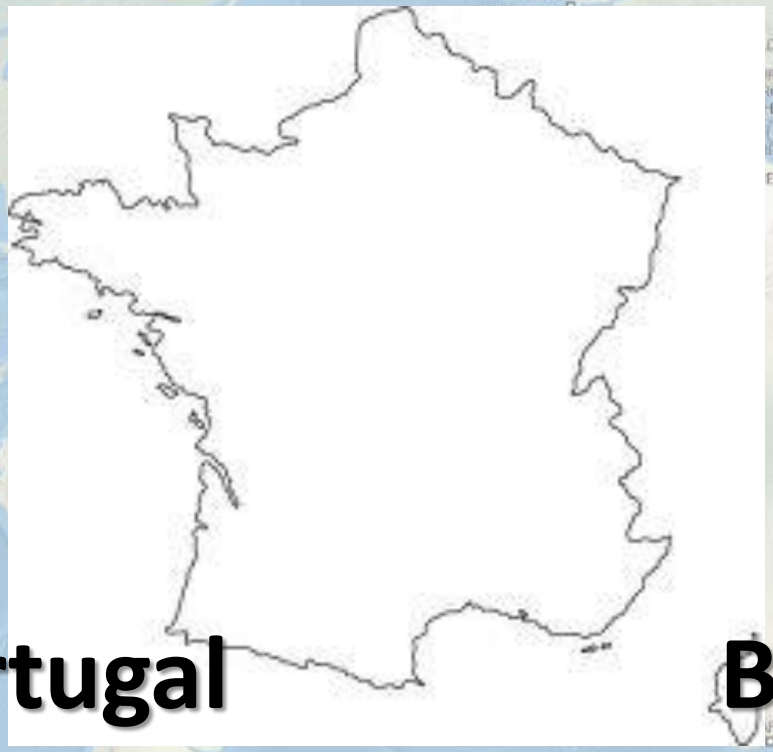

A)Portugal

B) Holland

C) France

D) Austria

Question 30

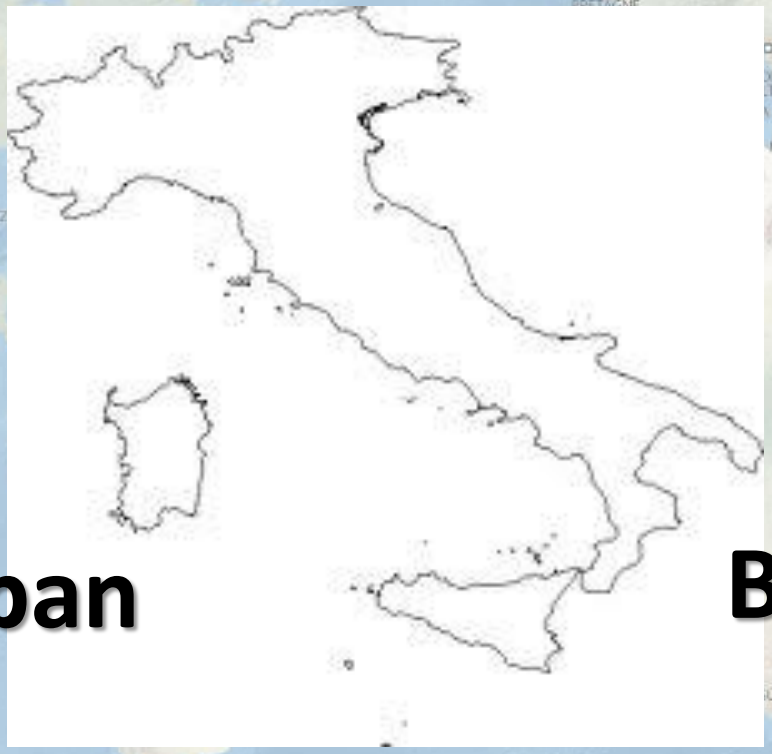

A)Japan

B) Greece

C) Cyprus

D) Italy

Answers

1. C
2. A
3. A
4. D
5. B
6. B
7. B
8. A
9. D
10. D
11. C
12. D
13. B
14. A
15. D
16. A
17. D
18. A
19. B
20. B
21. A
22. C
23. D
24. A
25. D
26. B
27. B
28. C
29. C
30. D